Math Quiz

Naviya Mohan

Class 1–2 (Basic Level)

Question 1

What is 5+3?

A 8

B 10

C 7

Answer 2

How many sides does a triangle have?

A 4

B 2

C 3

Question 3

43 + 30= ?

A 73

B 72

C 81

Class 3–4 (Intermediate Level)

Answer 1

43 + 30= ?

A 73

B 72

C 81

Question 2

Multiply: 4×3

A 14

B 12

C 15

Answer 03

If a pizza is cut into 8 slices and you eat 3, how many slices are left?

A 11

B 10

C 5

Class 5 (Advanced Level)

Question 1

What is 72÷8?

A 9

B 8

C 12

Answer 2

Write the fraction for three-fourths.

A 1/2

B 3/4

C 2/3

Question 3

A train travels 60 km in 1 hour.
How far will it go in 3 hours?

A 120km

B 100km

C 180km